Name: Date:

Count & Mark

Count the elements in each box and mark the correct number

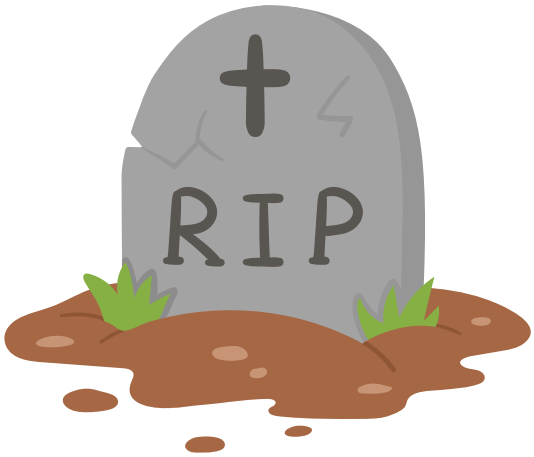

4 1 3 2

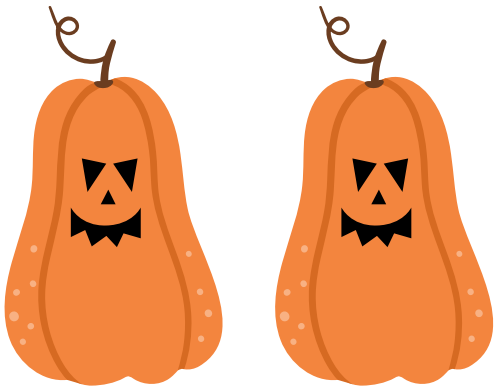

2 3 5 7

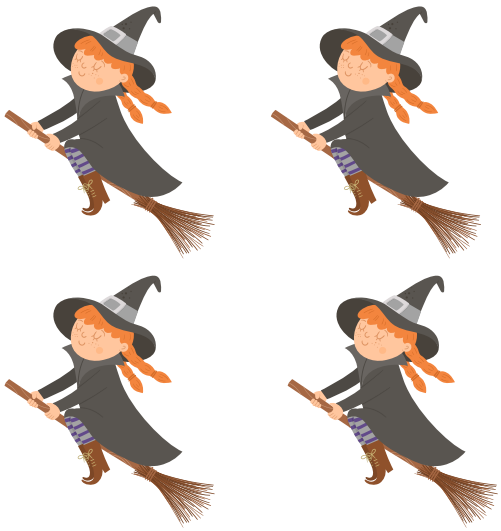

2 1 5 4

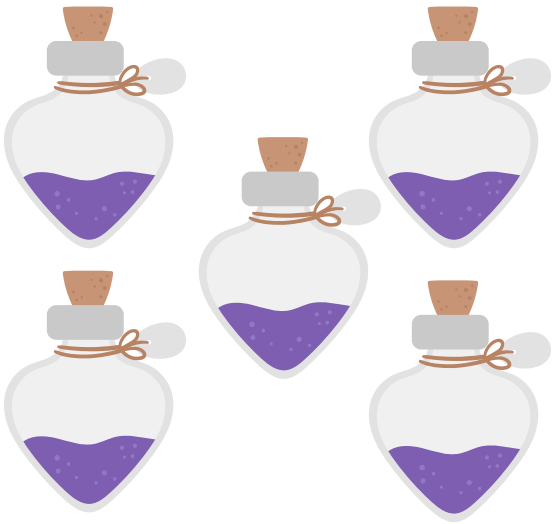

8 5 4 3

ASIAM.IE

Name: Date:

Count & Mark

Count the elements in each box and mark the correct number

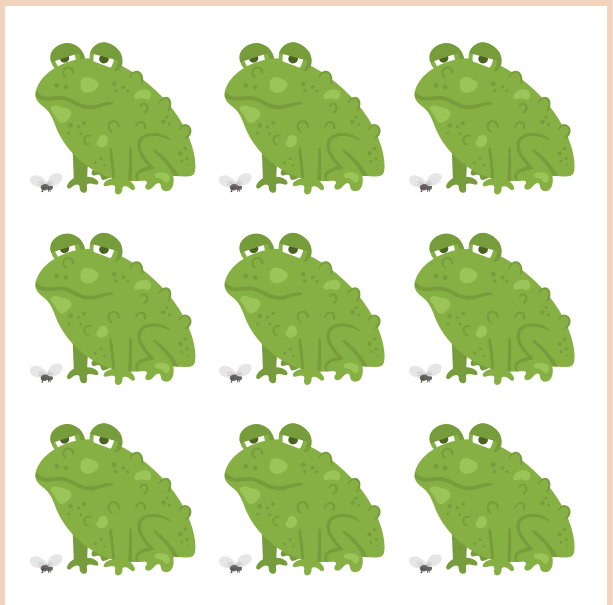

8 9 6 7

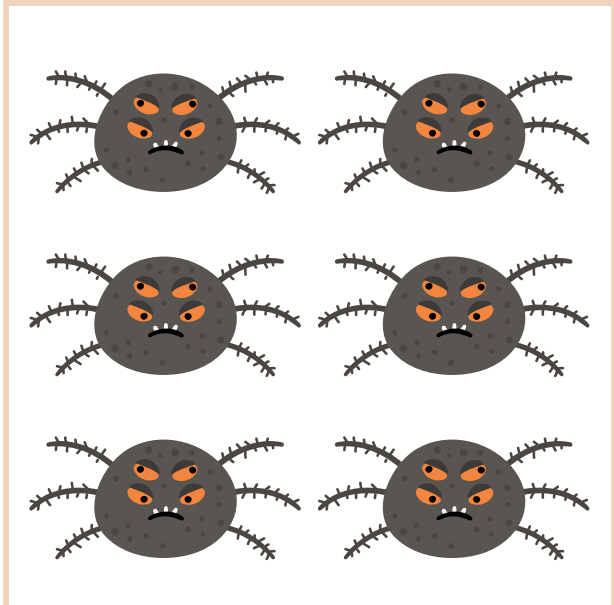

9 3 6 5

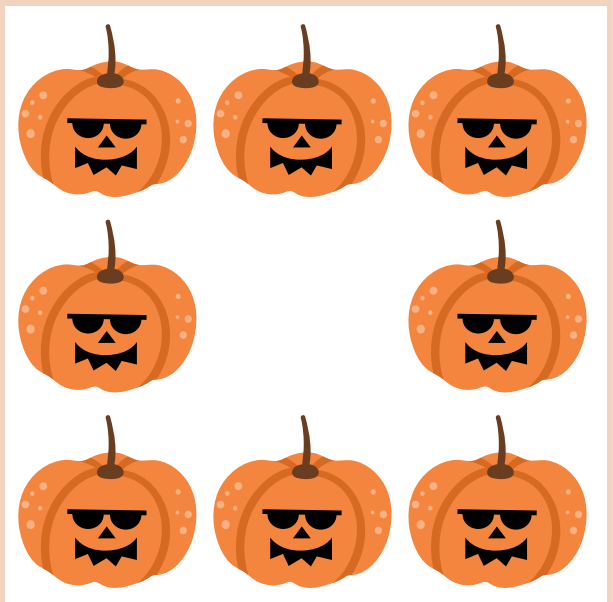

7 8 9 6

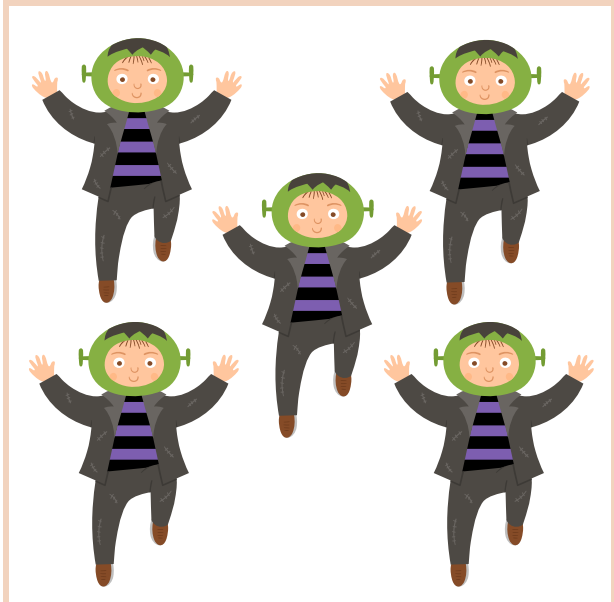

10 5 6 8

ASIAM.IE

Name: Date:

Count & Mark

Count the elements in each box and mark the correct number

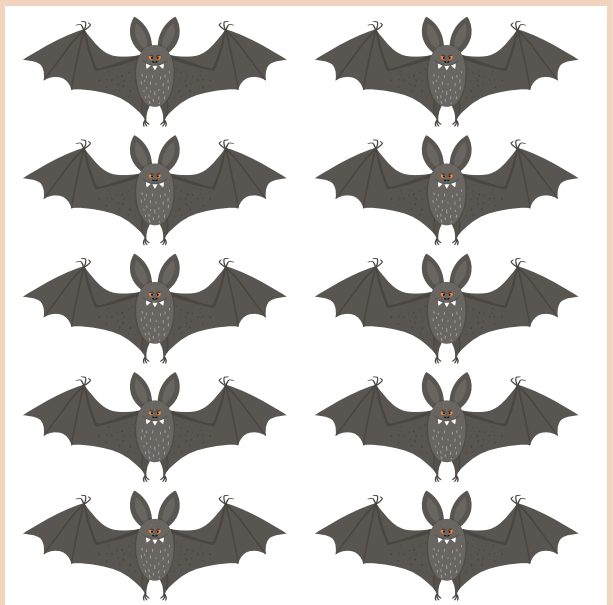

10 8 6 9

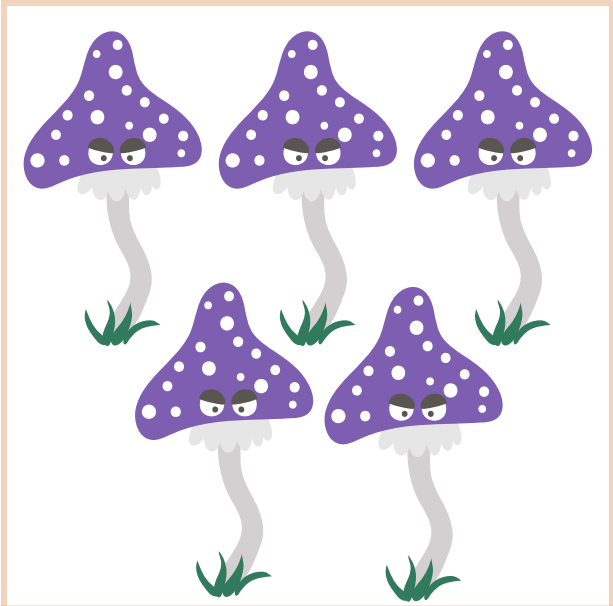

9 4 6 5

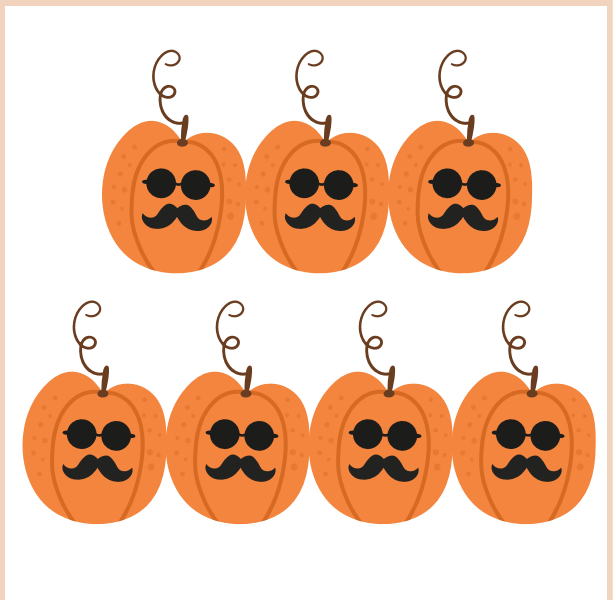

7 5 6 8

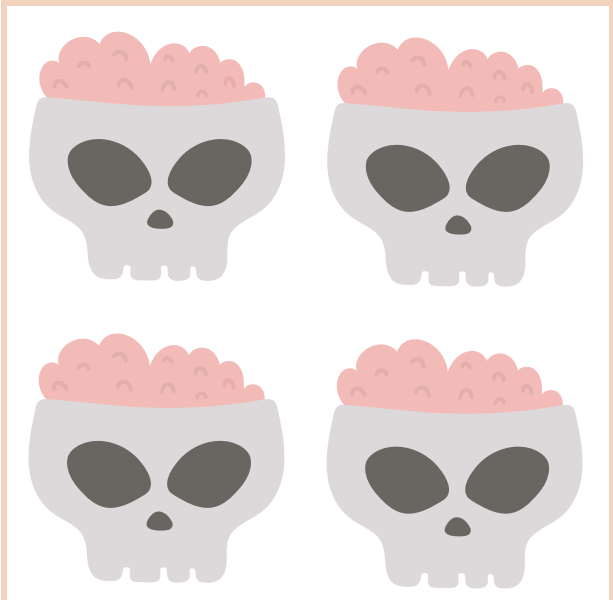

3 4 5 6

AS I AM .IE